Answer key

Name:_____

Lesson 38 - Chords and Arpeggios - Sheet 1

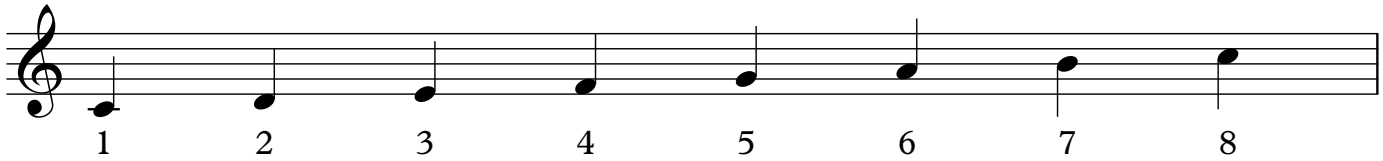

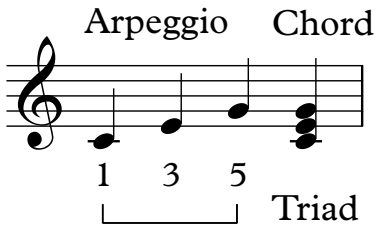

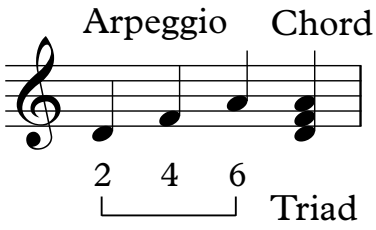

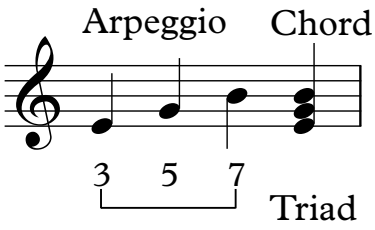

Directions - Write out the arpeggio and chord

1

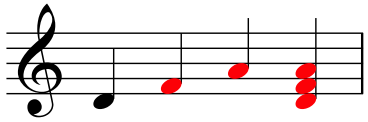

2

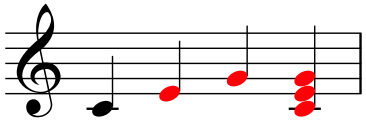

3

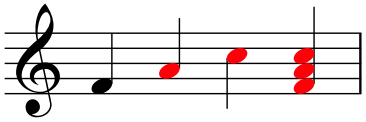

4

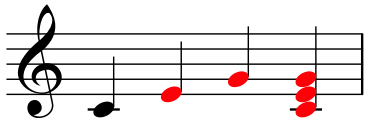

5

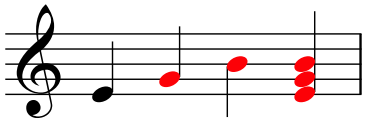

6

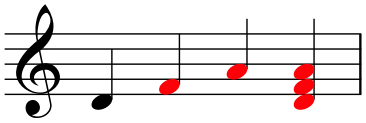

7

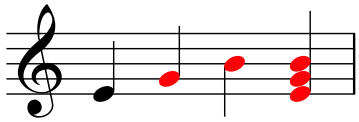

8

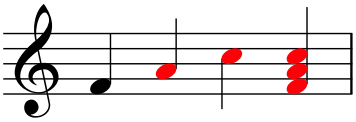

9

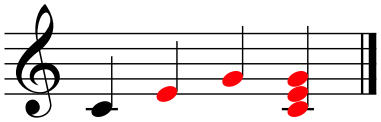

© 2016 SARAHTIM Music Publishing (Stephen Hill)
stephenhillcomposer@icloud.com / www.stephenhillcomposer.com

Name:_____

Lesson 38 - Chords and Arpeggios - Sheet 2

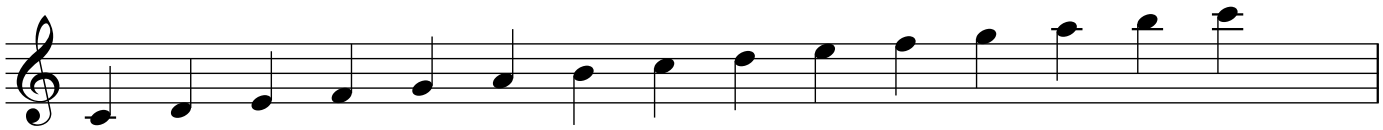

Directions - Write out the arpeggio and chord

1
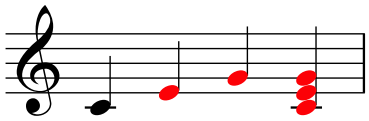

2
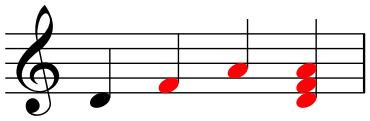

3
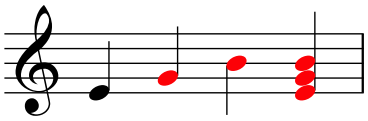

4
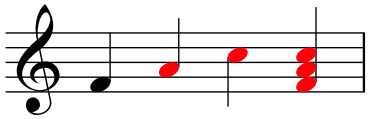

5
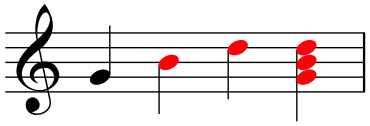

6
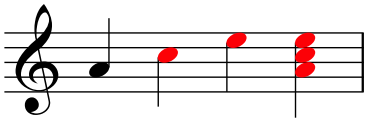

7
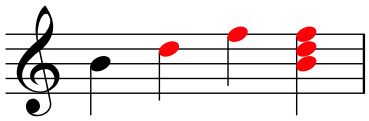

8
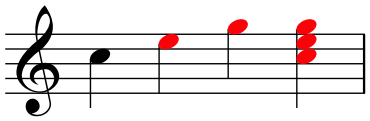

9
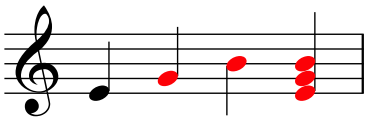

10
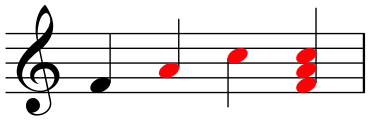

11
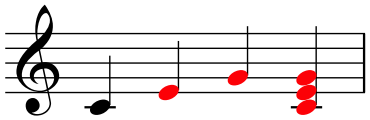

12
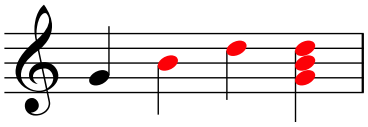

13
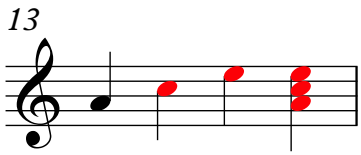

14
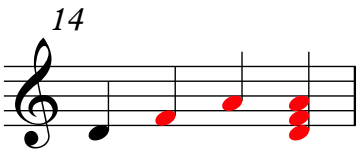

15
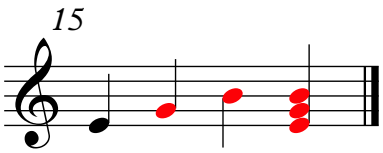

© 2016 SARAHTIM Music Publishing (Stephen Hill)
stephenhillcomposer@icloud.com / www.stephenhillcomposer.com

Name:_____

Lesson 38 - Major/Minor Chords and Arpeggios - Sheet 3

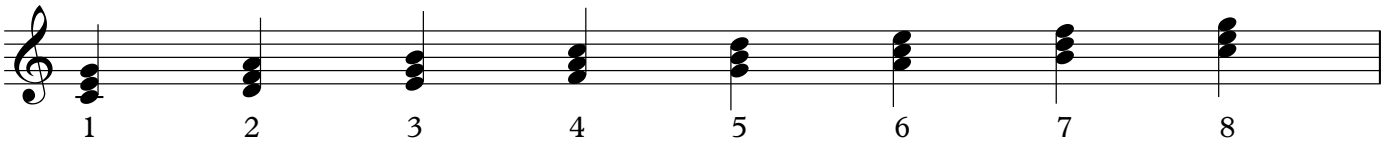

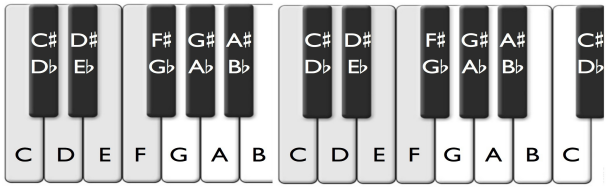

Count the 1/2 steps between the notes of each chord and then label whether each chord is major or minor.

1

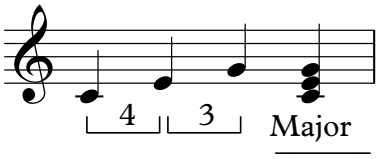

2

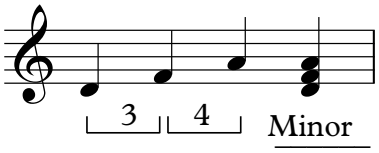

3

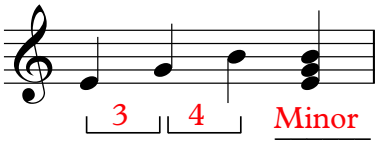

4

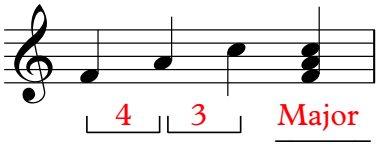

5

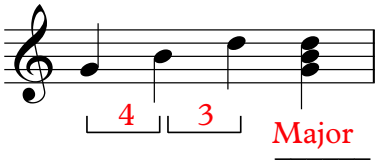

6

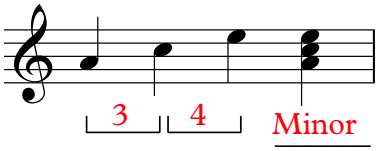

7

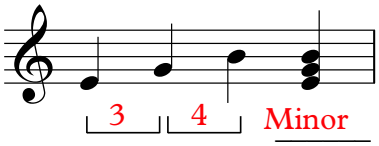

8

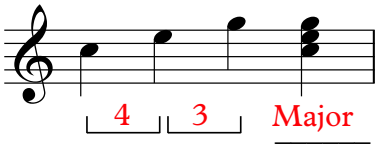

9

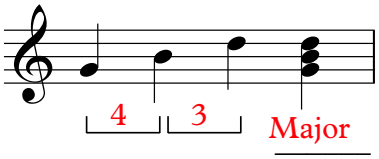

10

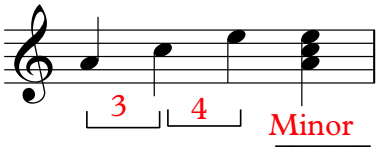

11

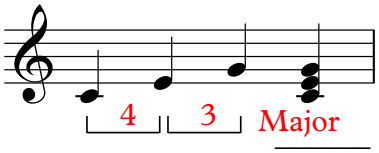

12

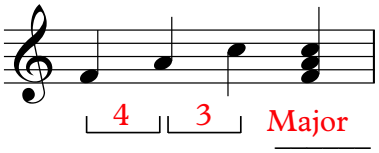

13

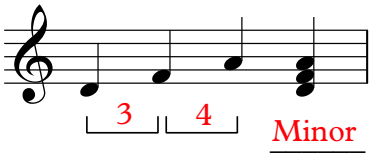

14

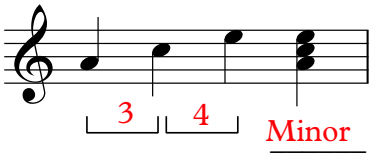

15

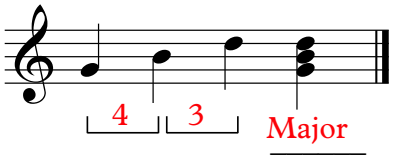

© 2016 SARAHTIM Music Publishing (Stephen Hill)
stephenhillcomposer@icloud.com / www.stephenhillcomposer.com